UPSC EPFO Previous Year Paper | 2017

Q1. Which one of the following is the synonym of the word written in capital letters in the sentence, "The FUNDAMENTAL character of an individual defines his entire life"?
(a) Productive
(b)Essential
(c)Successful
(d)Effective

Q2. Which one of the following is the synonym of the word written in capital letters in the sentence, "She has the habit of using HACKNEYED and redundant examples from her past even while dealing with the future generation"?
(a) Indifferent
(b) Imaginative
(c) Cliched
(d) Impressive

Q3. Which one of following is the synonym of the word written in capital letters in the sentence, "She is an IMMACULATE soul whose presence make all the difference"?
(a) Spotless
(b) Excited
(c) Extraordinary
(d) Unparalleled

Q4. Which one of the following is the antonym of the word written in capital letters in the sentence, "there is a great deal of ENMITY"?
(a) Amity
(b) Cooperation
(c) Dispute
(d) Hostility

Q5. Which one of the following is the antonym of the word written in capital letters in the sentence, "She was RELUCTANT to sell her car"?
(a) Anxious
(b) Happy
(c) Eager
(d) Unwilling

Q6. Which one of the following is the antonym of the word written in capital letters in the sentence, "I cannot comply with the QUEER regulations of your land"?
(a) Strange
(b) Nimble
(c) Everyday
(d) Customary

Q7. Which one of the following parts of the sentence, "As you know that the ignorant are easily duped", has an crror?
(a) As you know
(b) that the ignorant
(c) are easily duped
(d) No error

Q8. Which one of the following parts of the sentence, "After a lot of argument I brought him forward to my point of view", has an error?
(a) After a lot of argument
(b) I brought him forward
(c) to my point of view
(d) No error

Q9. Which one of the following parts of the sentence, 'Don't ask him how he is because if he starts talking about his health you'll never get off from him" has an error?
(a) Don't ask him how he is because
(b) If he starts talking about his health you'll never
(c) get off from him
(d) No error

Q10. Which one of the following words can be used as a substitute for the phrase, "A nursery where children of working parents are cared for while their parents are at work"?
(a) Sculler
(b) Creche
(c) Dormitory
(d) Refectory

Q11. Which one of the following words can be used as a substitute for the phrase, "That which cannot be taken by force"?
(a) Impossible
(b) Improbable
(c) Impeccable
(d) Impregnable

Q12. Which one of the following is the appropriate question tag in the sentence, 'Take a seat, _____"?
(a) shall you?
(b) can't you?
(c) won't you?
(d) would you?

Q13. Which one of the following is the appropriate question tag in the sentence, "Anyone can make mistakes, _____"?
(a) isn't it?
(b) shall they?
(c) can't they?
(d) is it?

Q14. Which one of the following phrasal verbs may be used in the blank space in the sentence, "He is fond of art and seems _____ (suited) to be an artist?
(a) fit out
(b) bring out
(c) cut out
(d) suit out

Q15. Which one of the following phrasal verbs may be used in the blank space in the sentence, "We were happy in the beginning, but now all the troubles have _____ (appeared)"?
(a) cropped up
(b) come about
(c) come out
(d) rushed in

Q16. Which one the following phrasal verbs may be used in the blank space in the sentence, "No one knows how it all____ (happened)"?
(a) came across
(b) came about
(c) came into
(d) came forward

Q17. Which one of the following phrasal verbs may be used in the blank space in the sentence, "I have to _____ (finish) this work before I leave tomorrow morning??
(a) clear up
(b) clean up
(c) finish up
(d) do away with

Q18. Which one of the following prepositions may be used in the blank space in the sentence, "He lived a hand _____ mouth existence, surviving on just a few rupees a week"?
(a) in
(b) to
(c) for
(d) inside

Q19. Which one of the following can be used as a substitute for the words written in capital letters in the sentence, "There is no meaning to CRY OVER THE SPILT MILK since the matter is over"?
(a) No use of worrying about
(b) No use of spilling now
(c) No use of celebration
(d) No use of asking for

Q20. Which one of the following can be used as a substitute for the words written in capital letters in the sentence, "Serving the sufferers is true YEOMAN'S SERVICE"?
(a) A risky job
(b) An amusing job
(c) An excellent work
(d) An unwanted job

Q21. Who is the author of the work, The Evolution of Provincial Finance in British India : A Study in the Provincial Decentralization of Imperial Finance?
(a) Dadabhai Naoroji
(b) Dr. B. R. Ambedkar
(c) M. N. Roy
(d) Jawaharlal Nehru

Q22.

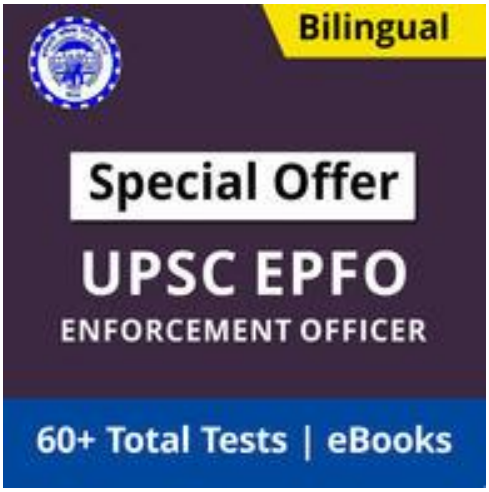

In the context of international affairs, which one of the following is correct about Lord Curzon?
(a) He advocated a pacifist policy.
(b) He wanted to establish a British sphere of influence over the Persian Gulf and Seistan.
(c) He wanted England and Russia to become friends against China.
(d) He wanted to lead a flag-waving mission to the USA

23. Which one of the following is correct about Assam in British India?
(a) It was a part of the North-East Frontier Agency
(b) It was made a province in 1865.
(c) It was separated from Bengal in 1874, and along with Sylhet made into a Chief Commissioner's province.
(d) It was a Princely State ruled by Ahom kings.

Q24. What were the peasant associations up in Kerala in the 1930s calle
(a) Kisan Sabha fb) Kirti Kisan
(c) Karshaka Sangam
(d) Kisan Morcha

Q25. Why did the Congress declare 9th May to be 'Ethiopia Day?
(a) Because the Ethiopians declared their support for the cause of Indian independence from British rule.
(b) Because Ethiopia became independent from Britain on that day.
(c) Because Ethiopia was attacked by Italy in carly 1936 and their resistance was considered freedom struggle.
(d) Because Ethiopian leaders denounced Mussolini.

Q26. Who set up the Mahamandal which Allahabad in 1910?
Bharat Stree first met in
(a) Annie Besant
(b) Meherbal Tata
(c) Saraladevi Chaudhurani
(d) Tarabai Shinde

Q27. Which one of the following is **not** a feature of the Non-Cooperation Movement?
(a) Economic boycott was intense and successful
(b) The middle class participated in very large numbers in the movement.
(c) It was marked by uneven geographical spread and regional variations.
(d) Along with Non-Cooperation, other Gandhian social reform movements like the anti- liquor campaign achieved some success.

Q28. Which one of the following publications was started by Khan Abdul Ghaffar Khan in 1928?
(a) Palchtun
(b) Khudai Khidmatgar
(c) Young India
(d) India Awakens

Q29. Who among the following was the founder of the Arya Mahila Samaj in the early 1880s?
(a) Swami Dayananda Saraswati
(b) Swami Vivekananda
(c) Pandita Ramabai
(d) Ramabai Ranade

Q30. Who among the following is considered to be the first Indian to go to jail in performance of his duty as a journalist?
(a) Mahatma Gandhi
(b) Rabindranath Tagore
(c) Lokmanya Tilak
(d) Surendranath Banerjee

Q31. Which of the following was/were the reason/ reasons for the lack of economic development in India in the 19th century?
I. Officially the British Government was committed to a policy of Laissez-faire, but it was actually a policy of discriminatory inter-ven tion.
2. European entrepreneurs had connections to banks and agency houses, while Indians had to rely on kin, family and caste men.
3.When plantations were transferred to individual capitalist ownership, native investors were deliberately ignored.
Select the correct answer using the code given below.
(a) I only
(b) 2 and 3 only
(c) I and 3 only
(d) I, 2 and 3

Q32. Which social reformer's autobiography. entitled Looking Hack, describes his experiences in setting up schools for women in Poona in the 1890s?
(a) Dhondo Keshav Karve
(b) K. T. Teiang
(c) JyotiraO Phule
(d) Dr. B, R. Ambedkar

Q33. Who was the first Director General of the Archaeological Survey of Indio?
(a) John Marshall
(b) Alexander Cunningham
(c) Mortimer W heeler
(d) Francis Buchanan

Q34.

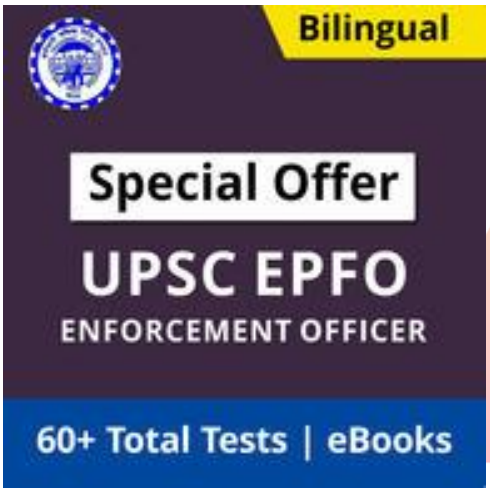

Which of the following works was not contribute oil by the famous social reformer Begun Rokeys?
(a) Ardhangi
(b) Griha
(c) Mother India
(d) Sultana's Dream

Q35. Which one of the following is not a characteristic of the Mughal chronicles?
(a) They present a continuous chronological record of events.
(b) They were a repository of factual information about the Mughals.
(c) They allow us to understand how imperial ideologies were created and disseminated.
(d) They contain brief biographies of the authors of the chronicles.

Q36. Which one of the following statements regarding an Overseas Citizen of India (OCT) is not correct?
(a) An Oct is a citizen of another country.
(b) An OCI possesses multiple-entry long-term visa for visiting India.
(c) An OCI is at par with NRIs in all matters.
(d) An OCI is not entitled to the fundamental right to equality of opportunity in public employment.

Q37. Which one of the following is **not** a feature of the Aadhaar (Targeted Delivery of Financial and other Subsidies, Benefits and Services) Act, 2016?
(a) Only citizens of India are entitled for enrolment under this Act.
(b) Both demographic and biometric information is to be submitted for enrolment.
(c) The Unique Identification Authority of India is responsible for enrolment and authentication under this Act.
(d) It is the responsibility of the Unique Identification Authority to ensure the security of identity of individuals.

Q38. Forced labour or beggar is a violation of which one of the following Articles of the Constitution of India?
(a) Article 16
(b) Article 17
(c) Article 19
(d) Article 23

Q39. Which one of the following statements regarding the Constituent Assembly of India is **not** correct?
(a) The Constituent Assembly was composed of members who had been elected indirectly by the Members of the Provincial Legislative Assembly
(b) The Constituent Assembly held its first sitting on 9th December, 1946.
(c) The seats in each province were distributed among the three main communities Muslim, Sikh and General, in proportion to their respective populations.
(d) "The method of selection in the case of representatives of Indian States was to be determined by the Governor General of India.

Q40. Which one of the following is not a constitutional body?
(a) The Election Commission of India
(b) The Finance Commission
(c) The Official Languages Commission
(d) The National Commission for Women

Q41. Which one of the following is not a feature of monopolistic competition?
(a) Large number of buyers and sellers in the market
(b) Differentiated products constitute the market

(c) Product in the market is homogeneous
(d) Selling costs are used for sale promotion

Q42. Social cost is higher than economic cost because
(a) society is bigger than economy
(b) society includes polity. While economy does not include it
(c) cost bome by bystanders is positive
(d) society includes both consumers and producers

Q43. Cess on coal at Rs. 100 per ton is a type of
(a) carbon tax
(b) carbon subsidy
(c) carbon incentive for technology
(d) carbon incentive for selling carbon permit

Q44. Core inflation is different from headline inflation because the former
(a) ignores articles of volatile nature in the price index
(b) considers articles of volatile nature in the price index
(c) is not based on commodity price index
(d) considers only core items of consumption in the price index

Q45. Who among the following is the author of the book, Choice of Techniques?
(a) A. K. Sen
(b) K. N. Raj
(c) V. K. R. V. Rao
(d) Sukhamoy Chakravarty

Q46. Which one of the following bodies has formulated the 'National Student Startup Policy', Launched by the President of India in November 2016?
(a) UGC
(b) N CERT
(c) AIU
(d) AICTE

Q47. Who among the following was the Chairman of the Working Group for determining the methodology for construction of Producer Price Index (PPl) in India (2014)?
(a) Sumitra Chaudhury
(b) D V. Subbarao
(c) Abhijit Seri
(d) B. N. Goldar

Q48. Which one of the following schemes is aimed at all-round development of adolescent girls in the age group of 11-18 years and making them self-
reliant?
(a) RGSEAG
(b) IGMSY
(c) N MEW
(d) IZNIK

Q49. Panchayats (Extension to the Scheduled Areas) Act, 1996 permits self. governance of natural resources by
(a) Gram Sabha
(b) Gram Panchayat
(c) the Chairman of Gram Panchayat
(d) forest dwellers of a village situated in the areas mentioned in the Fifth Schedule of the Constitution of India

50. Which one of the following countries is not a member of WTO?
(a) Japan
(b) China
(c) Iran
(d) Russia

Q51. A StandUp enterprise can be established in
1. farming sector
2. manufacturing sector
3. service sector 4. trading sector
Select the correct answer using the code given below.
(a) 1, 2 and 4
(b) 1, 3 and 4
(c) 1, 2 and 3
(d) 2, 3 and 4

Q52. Who among the following were conferred with Rajiv Gandhi Khel Ratna Award for the year 2016?
1. Jim Rai
2. Dipa Karmakar
3. P. V. Sindhu
4. Sakshi Malik
Select the correct answer using the code given below.
(a) 2 and 3 only.
(b) 2, 3 and 4 only
(c) 1 and 4 only
(d) I. 2, 3 and 4

Q53. 1SRO in August 2016 successfully test launched Supersonic Combustion Ramjet (Scramjet) Engine. Which of the following statements with regard to Scramjet Engine is/are correct?
1 It can efficiently operate both in subsonic and supersonic combustor modes.
2. India is the first country to demonstrate the flight testing of a Scramjet Engine.

Select the correct answer using the code given below,
(a) 1 only
(b) 2 only
(c) Both 1 and 2
(d) Neither 1 nor 2

Q54. Startup Hubs are agreed to be set up in
I. IIITs
2. IISERs
3. Ws
4, Central Universities

Select the correct answer using the code given below.
(a) 1. 2 and 3
(b) 1 and 4 only
(c) 3 and 4 only
(d) 1, 3 and 4

Q55. Standup India Programme envisages each bank branch to give loan between Rs. 10 lakh to Rs. 100 lakh
1. to at least one SC/ST borrower
2. to at least one woman borrower
3. to at least one rural unemployed youth borrower
Select the correct answer using the code given below.
(a) 1 only
(b) 2 and 3
(C) 1 and 3
(d) 1 and 2

Q56.

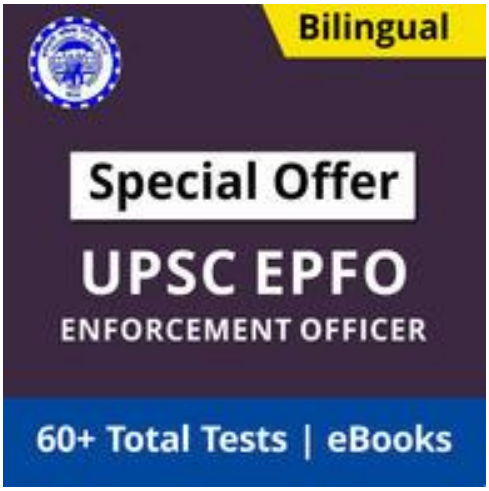

In case of gold, revenue is recognized in the accounting period in which the gold is
(a) delivered
(b) sold
(c) mined
(d) identified to be mined

Q57. As per the traditional approach, the expense to be matched with revenue is based on
(a) original cost
(b) opportunity cost
(c) replacement coat
(d) cash cost

Q58. Preliminary expenses are the examples of
(a) capital expenditure
(b) capital gain
(c) deferred revenue expenditure
(d) revenue expenditure /expense

Q59. Depreciation of fixed assets is an example of
(a) deferred revenue expenditure
(b) capital expenditure
(c) capital gain
(d) revenue expenditure/expense

60. In the context of accounting, the term IFRS stands for
(a) International Financial Reporting Standards
(b) Indian Financial Reporting Standards
(c) Indian Financial Reporting System
(d) International Financial Reporting System

Q61. From the information given below, calculate the sum insurable
Date of fire-01.03.2016
Turnover from 01.03.2015 to 29.02.2016—F 88,00,000
Agreed GP ratio-20%
Special circumstances clause provided for the, increase of turnover by 10%
(a) Rs. 19,3(,000

(b) Rs. 48,40,000
(e) Rs. 10,32,000
(d) Rs. 24,20,000

Q62. Income and Expenditure Account is
(a) Real Account
(b) Personal Account
(c) Nominal Account
(d) Capital Account

Q63. Legacies are generally
(a) capitalized and taken to Balance Sheet
(b) treated as income
(c) treated as expenditure
(d) NI capitalized and taken to Suspense Account

Q64. The abnormal loss on consignment is credited to
(a) Profit and Loss Account
(b) Consignee's Account
(c) Consignment Account
(d) Income and Expenditure Account

Q65. When goods are purchased for the Joint Venture, the amount is debited to
(a) Purchase Account
(b) Joint Venture Account
(c) Venturer's Capital Account
(d) Profit and Loss Account

Q66. Consider the following information
Rate of gross profit-25% on
cost of goods sold
Sales—Rs. 20,00,000
Which one of the following is the
amount of grass profit?
(a) Rs. 5,00,000
(b) Rs. 6,25,000
(c) Rs. 3,75,000
(d) Rs. 4,00,000

Q67. Branch Account under Debtors System is
(a) Real Account
(b) Personal Account
(c) Nominal Account
(d) Liability Account

Q68. The cost of electric power should be apportioned over different departments according to
(a) horsepower of motors
(b) number of light points
(c) horsepower multiplied by machine hours
(d) machine hours

Q69. Under which Schedule of the Companies Act, 2013, the formats of financial statements are prescribed?
(a) Schedule I
(b) Schedule II
(c) Schedule III
(d) Schedule IV

Q70. In the absence of any provision in the partnership agreement. profits and losses arc shared by the partners
(a) in the ratio of the capital of partners
(b) equally
(c) in the ratio of loans given by them to the partnership firm
(d) in the ratio of the initial capital introduced by the partners

Q71. Works Committee. Safety Committee and Canteen Management Committee are
the examples of
(a) workers' participation in management
(b) workers' education schemes
(c) workers' cooperatives
(d) workers' suggestion schemes

Q72. Which one of the following is not part of the aims and purposes of the ILO as per Philadelphia Declaration?
(a) Labour is not a commodity.
(b) Freedom of expression and of association are essential to sustained progress.
(c) Poverty anywhere constitutes danger to prosperity everywhere.
(d) The war against want requires to be carried on with unrelenting vigour within each nation and is solely the responsibility of the government.

Q73. Which one of the following is an exception from the five functional types of unionism identified by Robert Hoxie?
(a) Business Unionism
(b) Predatory Unionism
(c) Revolutionary Unionism
(e) Evolutionary Unionism

Q74. Which one of the following is the process in which representatives of workmen and employer involved in an industrial dispute are

brought together before a third person or group of persons who facilitates/facilitate through mediation to reach a mutually satisfactory agreement?
(a) Arbitration
(b) Adjudication
(c) Conciliation
(d) Collective negotiation

Q75. Questions relating to the application or interpretation of a standing order certified under the Industrial Employment (Standing Orders) Act, 1916 may be referred to
(a) Industrial Tribunal
(b) Labour Commissioner
(c) Labour Court
(d) Industrial Employment Court

Q76. A union whose membership may cover workers employed in many industries, employment and crafts is known as
(a) industrial union
(b) general union
(c) craft union
(d) region-cum-industry level union

Q77. Which one of the following perspectives of industrial relations is based on the assumption that both the parties strive (and have opportunity) to exercise economic (wages and benefits) as well as political (control) power?
(a) Pluralistic perspective
(b) Unitary perspective
(c) Radical perspective
(d) Trusteeship perspective

Q78. The provision of workers' participation in management of industries is provided under
(a) Article 39A of the Constitution of India
(b) Article 43A of the Constitution of India
(c) Article 42 of the Constitution of India
(d) Article 43B of the Constitution of India

Q79. Which one of the following is not a trade union security measure?
(a) Closed shop system
(b) Agency shop system
(c) Open shop system
(d) Union shop system

Q80. Which one of the following is statutory machinery functioning at the central level?
(a) Central Implementation and Evaluation Committee
(b) Central Board for Workers' Education
(c) Standing Labour Committee
(d) Employee's State Insurance Corporation

Q81. Which one of the following explains the 'citizen concept' of labour?
(a) Labour is largely regarded by the employers as operating organizations in industry.
(b) Labour is affected by the law of demand and supply.
(c) Labour has a right to be consulted in regard to the terms and conditions under which they are supposed to work.
(d) Labour is a cog in the machine.

Q82. Who among the following can be appointed as the Chairman of the Central Advisory Board constituted by the Central Government under the Minimum Wages Act, 1948?
(a) One of the independent members of the Board
(h) One of the employers' represen-tatives of the Board
(c) One of the employees' represen-tatives of the Board
(d) A functionary of the Central Government nominated by the Government

Q83. Which one of the following comes under the 'State List' under the Seventh Schedule of the Constitution of India?
(a) Relief of the disabled and unemployable
(b) Regulation of labour and safety in mines
(e) Regulation and control of manufacture, supply and distribution of salt
(d) Social security and social insurance

Q84. The assumption that "man is selfish and self-centered, and always tries to achieve his own ends even at the cost of others" explains which theory of labour welfare?
(a) Placating theory
(b) Police theory
(c) Religious theory
(d) Philanthropic theory

Q85. Dr. Aykroyd's formula is associated with determination of
(a) fair wage
(b) minimum wage

(c) living wage
(d) real wage

Q86. 'Everyone as a member of the society has the right to social security, and is entitled to realization through national efforts and international cooperation and in accordance with the organization and resources of each state of economic, social and cultural rights indispensable for his dignity and free development of his personality." This statement which is emphasizing the importance of social security has been expressed in which of the following?
(a) Universal Declaration of Human Rights
(b) Philadelphia Declaration of the ILO,
(c) Report of the First National Commission an Labour
(d) Directive Principles of State Policy of the Indian Constitution

Q87. For the first time in India, medical benefit as a non-cash benefit was provided under
(a) the Employees' State Insurance Act, 1948
(b) the Factories Act, 194 8
(c) the Maternity Benefit Act, 1961
(d) the Mines Act, 1952

Q88. Which one of the following is the correct set of contingencies identified by William Beveridge in his comprehensive social security scheme?
(a) Want, disease, ignorance, squalor and idleness
(b) Want, sickness, disability, squalor and idleness
(c) Want, disease, old age, squalor and unemployment
(d) Disease, invalidity, old age, unemployment and ignorance

Q89. Which one of the following statements is not correct for Atal Pension Yojana?
(a) There is guaranteed minimum monthly pension for the subscribers ranging between Rs. 1,000 and Rs. 5,000 per month.
(b) The benefit of minimum pension would be guaranteed by the Government of India.
(c) Government of India co-contributes 50% of the subscriber's contribution or Rs. 1,000 per annum, whichever is lower.
(d) It is applicable to all citizens of India aged above 40 years.

Q90. Which one of the following is the amount of annual premium of the Pradhan Mantri Suraksha Bima Yojana (PMSBY) for accident and disability cover up to Rs.2,00,000?
(a) Rs. 100
(b) Rs. 50
(e) Rs. 20
(d) Rs. 12

Directions: The following two (2) items consist of two statements, Statement and Statement II. Examine these two statements carefully and select the correct answer using the code given below.
Code:
(a) Both the statements are individually true and Statement II is the correct explanation of Statement I
(b) Both the statements are individually true but Statement II is not the correct explanation of Statement I
(c) Statement I is true but Statement II is false
(d) Statement I is false but Statement II is true

Q91. Statement I:
The force on Moon due to Earth is the action, while the force on Earth due to Moon is the reaction.
Statement II:
To every action, there is an equal and opposite reaction.

Q92. Statement I:
It is a common observation that if we place a glass of ice-water on a table at room temperature, the ice-water will get warmer.
Statement II:
Heat is energy that flows between a system and its environment because of temperature difference between them.

Q93.

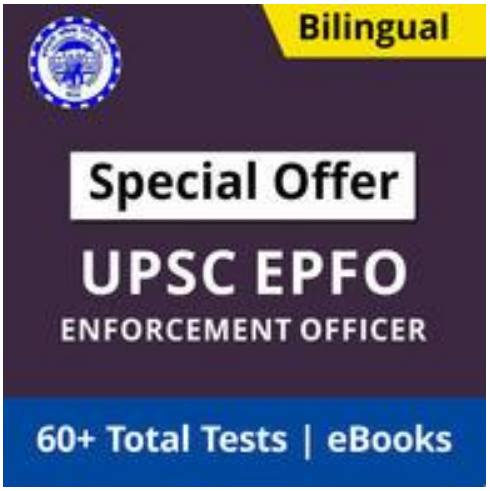

Which one of the following materials is not diamagnetic at Standard Temperature and Pressure (STP)?
(a) Nitrogen
(b) Sodium chloride
(c) Water
(d) Iron

Q94. Which one of the following gases has the highest solubility in water?
(a) Chlorine
(b) Ammonia
(c) Carbon dioxide
(d) Nitrogen

Q95. Bleaching powder contains
(a) nitrogen
(b) iodine
(c) chlorine
(d) bromine

Q96. What is the causal agent of Chikungunya?
(a) Non-chlorophyllous bacterium
(b) Nematode
(c) Virus
(d) Fungus

Q97. Bio-remediation is a technology which is being extensively utilized in controlling
(a) global warming
(b) melting of glaciers
(c) ozone depletion
(d) heavy metal pollutions

Q95. Beauty of some historical monuments is greatly affected by the growth of certain living organisms. These living organisms belong to which one of the following groups?
(a) Amphibious plants
(b) Lichens
(e) Bacteria
(d) Viruses

Q99. Which one of the following has the characteristics of both an animal as well as a plant?
(a) Fern
(b) Moss
(c) Earthworm
(d) Euglena

Q100. In order to save the stored food grams from insects, farmers usually mix with them
(a) Neem leaves
(b) Mango leaves
(c) Nepal leaves
(d) Orange leaves

Q101. CD-ROM is a
(a) secondary memory
(b) magnetic memory
(c) memory register
(d) semiconductor memory

Q102. WAP stands for
(a) Wireless Addition Protocol
(h) Wireless Automation Protocol
(c) Wireless Adoption Protocol
(d) Wireless Application Protocol

Q103. Bluetooth techno1ogy allows
(a) sending of files within the range of 10 km
(b) sending an e-mail
(c) wireless connection between venous devices/ equipment's over short distances
(d) downloading of movies from Internet

Q104. Which one among the following s not a basic function of a computer?
(a) Accept and process data
(b) Store data
(c) Scan text
(d) Accept input

Q105. Which one of the following is hardware?
(a) Power point
(b) Control unit
(c) Printer driver
(d) Operating system

Q106. Two vehicles which are 100 km apart are running towards each other in a straight line. In how much time will they meet each other provided they follow a uniform speed of 45 km per hour and 80 km per hour respectively?
(a) 60 minutes

(b) 55 minutes
(c) 48 minutes
(d) 45 minutes

Q107. The price of an article is increased by 20%, Further, there is a tax of 5% on the increment. If the article costs Rs. 1,331 to the customer, then what was the price of the article before the increase in price?
(a) Rs. 1,000
(b) Rs. 1,064
(c) Rs. 1,100
(d) Rs. 1,200

Q108. A cricket bat is purchased at 20% discount. If the selling price of the bat is Rs. 1,000, what was the original price of the bat?
(a) Rs. 1,100
(b) Rs. 1,200
(c) Rs. 1,225
(d) Rs. 1,250

Q109. Which one of the following diagrams is most appropriate to the statement, "Tea-producing places are either in Assam or in Bengal"?

(a)
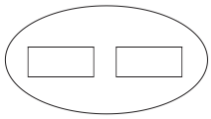

(b)
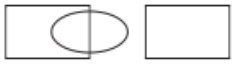

(c)
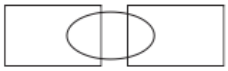

(d)
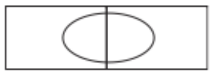

Q110. Suppose, the remainder obtained while dividing x by 61 is 2. What is the remainder obtained while dividing x^7 by 61?
(a) 2
(b) 4
(c) 5
(d) 6

Q111. What is the maximal number of spherical balls of radius 1 cm each that can be placed inside a cubical box of height 10 cm?
(a) 25
(b) 125
(c) 250
(d) 1000

Q112. In a city, 80% population eat rice and 90% of the rice eaters are non-vegetarians. Then what percent of the population are vegetarian rice eaters?
(a) 7.2
(b) 8
(c) 9
(d) 10

Q113. Two vehicles A and B travel with uniform speed 30 km per hour and 60 km per hour respectively in the same direction, They start at the same time and from the same place for a distance of 120 km. The faster vehicle B reaches the destination and travels back with the same speed. Assume that the loss of time to change the direction is negligible. If x is the distance travelled by the slower vehicle A before the two vehicles cross each other, then x is
(a) 70 km
(b) 75 km
(c) 80 km
(d) 90 km

Q114. The price of a bottle of cold drink is Rs. 10. One bottle of cold drink can also be bought by returning 10 empty bottles. A person has Rs. 1,000 and 19 empty bottles. Assuming that the person can consume any number of bottles he buys, what will be the number of empty bottles he possesses at the end if he buys maximum number of bottles of cold drink and consumes all?
(a) 0
(b) 1
(c) 2
(d) 3

Q115. If the radius of the new spherical container is double the radius of the old spherical container, then the ratio of the volume of the new container and the volume of the old container is
(a) 2 : 1
(b) 4 : 1

(c) 8 : 1
(d) 2π : 1

Q116. A container is filled with 300 litres of hydrogen gas. The first day it loses 100 litres of hydrogen gas and everyday it loses on-third of the volume it lost in the previous day. Then the container
(a) loses entire hydrogen gas in 3 days
(b) loses entire hydrogen gas in 10 days
(c) loses 150 litres of hydrogen gas in 10 days
(d) possesses at least 150 litres of hydrogen gas on 100th day

Q117. The area of the smallest circle which contains a square of area 4 cm^2 inside is
(a) π cm^2
(b) 2π cm^2
(c) 3π cm^2
(d) 4π cm^2

Q118.

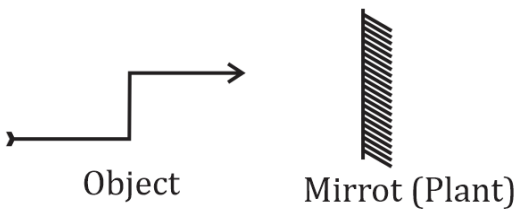

Consider the following figure:

Which one of the following is the image of the object in the mirror?

(a)
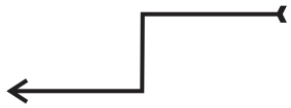

(b)
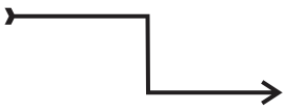

(c)
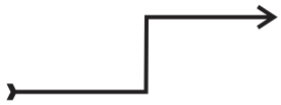

(d)
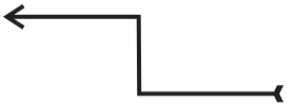

Q119. Three persons A, B and C run a business together and their shares are 17%, 37% and 46% respectively, Any profit they earn is distributed according to proportion of their shares. If the difference of the profits of B and A on a given date is Rs. 1,000, what is the profit of C on that day?
(a) Rs. 2,300
(b) Rs. 2,350
(c) Rs. 2,450
(d) Rs. 4,600

Q120.

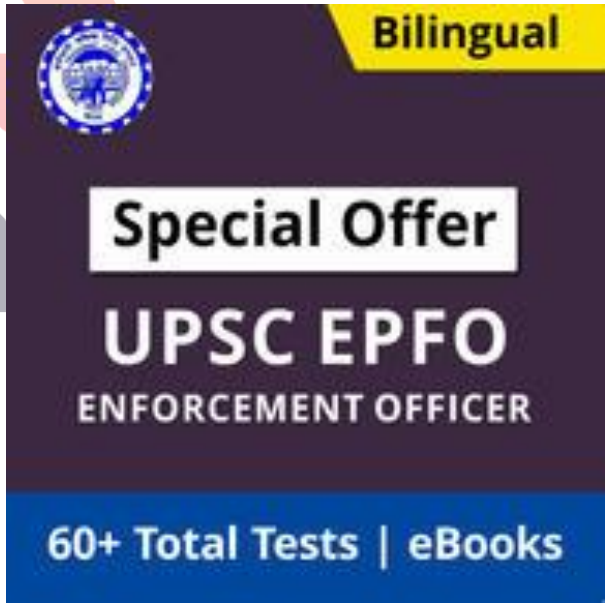

The circumference of a circle is 2π cm. Then the area of a square inscribed in the circle is
(a) $\frac{\pi}{2}$ cm^2
(b) 1 cm^2
(c) 2π cm^2
(d) 2 cm^2